1.

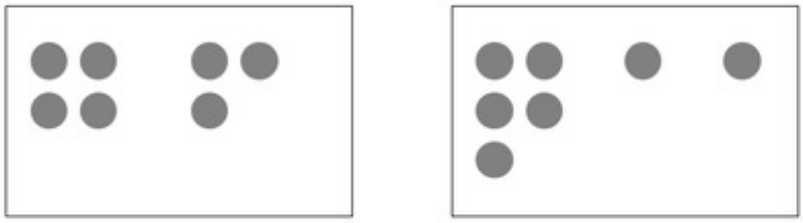

OA Equality Number Sentences

Task

Compare the number of circles in each box. If they are equal, write a number sentence. For example:

$$4 + 3 = 5 + 1 + 1$$

If they are not equal, write "not equal."

a.

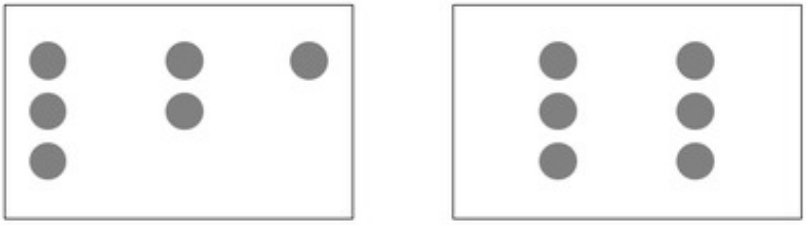

b.

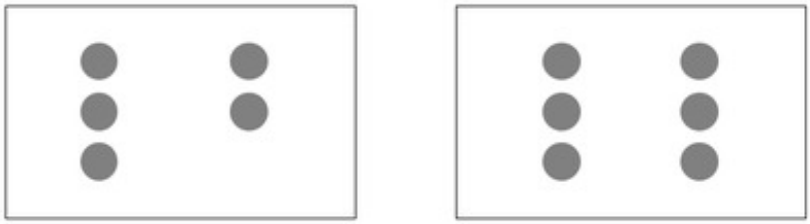

c.

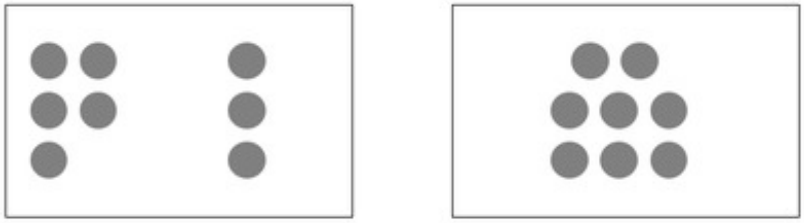

d.

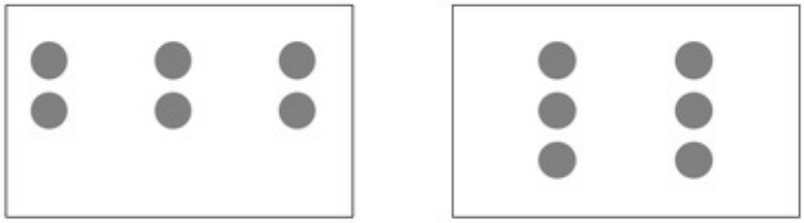

e.

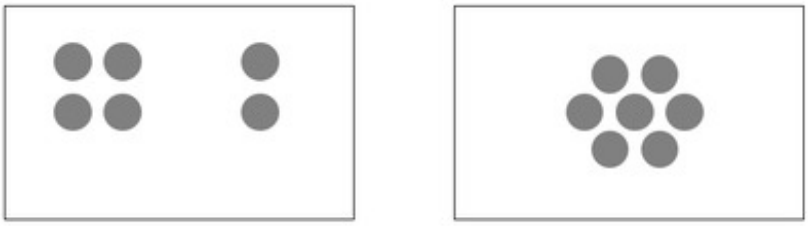

f.

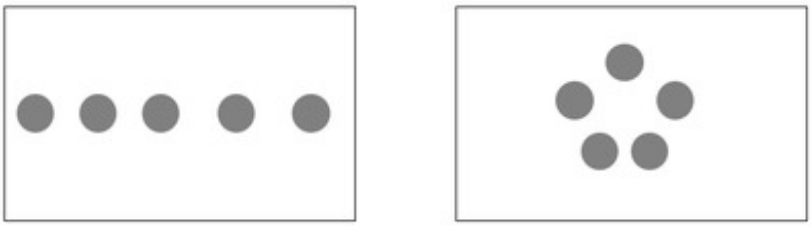

1.OA Equality Number Sentences
Typeset May 4, 2016 at 22:14:20. Licensed by Illustrative Mathematics under a
Creative Commons Attribution-NonCommercial-ShareAlike 4.0 International License .